CHEMISTRY PAPER 2

MANYAM FRANCHISE
Discover!Learn!Apply

No. 1. Use the information in the table below to answer the questions that follow. The letters do not represent the actual symbols of the elements.

Element	*Atomic Number*	*Meltrng Point* CC)
R	***11***	*97.8*
S	***12***	*650.0*
T	***15***	*44.0*
U	***17***	*-102*
V	***18***	*-189*
w	***19***	*64.0*

(a) Give reasons why the melting point of:

(i) S is higher than that of R; (1 mark)

- Metalic bonds in S are stronger than in R

(ii) V is lower than that of U. (2 marks)

- V is monoatomic while U is diatomic
- The Van der Waals force in V are weaker than in U

(b) How does the reactivity of W with Chlorine compare with that of R with chlorine? (2 marks)
Explain.

- W reacts more vigorously
- It is easier to lose the odur/valence electrons in W than in T
- W is more electropositive than R
- Reactivating of groups elements. Increases down the group

(c) Write an equation for the reaction between T and excess oxygen. (1 mark)

- $4T_{(s)} + 5O_{2\,(g)} \longrightarrow 2T_2O_{5(g)}$

(d) When 1.15g of R were reacted with water, 600cm3 of gas was produced. Determine the relative atomic mass of R. (Molar gas volume = 24 000 cm3). (3 marks)

$2R_{(s)} + 2H_2O_{(l)} \longrightarrow 2ROH_{(aq)} + H_{2\,(g)}$

Moles of gas = $\frac{600}{24000}$ = 0.025 moles

Moles of R = 2 x 0.025
= 0.05moles

RAM = $\frac{1.15}{0.09}$ = 23

(e) Give one use of element V. (1 mark)

- *Used in florescent bulbs / lumbs*
- *Used in arc welding*
- *Used in fire extinguishers*
- *Used as a preservative in museum*

MANYAM FRANCHISE
Discover!Learn!Apply

No. 2 .Describe the process by which Nitrogen is obtained from air c scale. (4 marks)

- *Filter the air/ electrostatic precipitation/ Purify the air*
- *Pass air through NaOH in KOH to remove CO_2*
- *Cool to remove to remove water vapour*
- *Cool the remaining gases from a liquid air*
- *Perform fractural distillation of liquid air*
- *Nitrogen is collected at – 196^0 C*

***(a)**

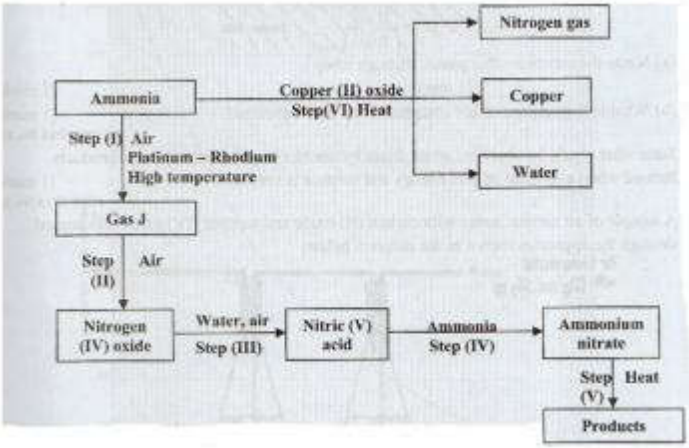

(b) Study the flow chart below and answer the questions that follow.*

(i) Identify gas J.(1 mark)

- *Nitrogen II Oxide (NO)*

(ii) Using oxidation numbers, show that ammonia is the reducing agent in step (VI)(2 marks)

- $4NH_{3\,(g)} + 3\,CUO \rightarrow 2N_{2\,(g)} + 3H_2O_{(l)} + 3\,Cu$
- *Oxidation no of N in ammonia increases from -3 to 0*
- *Oxidation number of reducing agent increases*
- *Oxidation number Cu decreases from + 2 to O hence an oxidizing agent Ammonia is a reducing agent*

(iii) Write the equation for the reaction that occurs in step (V). (1 mark)

- $NH_4NO_{3(s)\ or\ (aq)} \rightarrow N_2O_{(g)} + 2H_2O_{(g\ or\ l)}$

(iv) Give one use of ammonium nitrate. (1 mark)

- *Fertilizer*
- *Explosive*

(c) The table below shows the observations made when aqueous ammonia was added to cations of elements E, F and G until in excess.

Cation of	***Addition of a few drops of Aqueous ammonia.***	***Addition** of excess aqueous **ammonia***
E	*White precipitate*	*Insoluble*
F	*No precipitate*	*No precipitate*
G	*White precipitate*	*Dissolves*

(i) ***Select the cation that is likely to be Zn^{2+}*** *(1 mark)*

- *G or G^{2+}*

MANYAM FRANCHISE
Discover!Learn!Apply

(ii) Given that the formula of the cation of element E is E^{2+} , ionic equation for the reaction between E^{2+}(aq) and aqueous ammonia. (1 mark)

- $E^{2+}_{(ag)} + 2OH^{-}_{(ag)} \rightarrow E(OH)_{2(s)}$

No.3.(a) Methanol is manufactured from carbon (IV) oxide and hydrogen gas according to the equation:

$$CO2\ (g) + 3H_2(g) \rightleftharpoons CH_3OH_{(g)} + H_2O(g)$$

The reaction is carried out in the presence of a chromium catalyst at 700K and 30kPa. Under these conditions, equilibrium is reached when 2% of the carbon (IV) oxide is converted to methanol

(i)How does the rate of the forward reaction compare with that of the reverse reaction when 2% of the carbon (IV) oxide is converted to methanol?(1 mk)

- Rate of forward reaction is equal to tare of backward reaction

(ii)Explain how each of the following would affect the yield of methanol:

I Reduction in pressure (2mks)

- Production will reduce since equilibrium will shift backward so as to raise the pressure.

II Using a more efficient catalyst (2mks)

- No change in amount of methanol since a catalyst will help reaction to come to equilibrium

(iii) If the reaction is carried out at 500K and 30kPa, the percentage of carbon (IV) oxide converted to methanol is higher than 2%

I what is the sign of ΔH for the reaction? Give a reason (2mks)

- Negative: the reaction is exothermic since it requires low temperature to be fast.

II Explain why in practice the reaction is carried out at 700K but NOT at 500K (1mk)

- To ensure that the reacting particles posses more activation energy

(b)Hydrogen peroxide decomposes according to the following equation:

$$2H_2O_2(aq) \rightarrow 2H_2O(l) + O_2\ (g)$$

In an experiment, the rate of decomposition of hydrogen peroxide was found to be 6.0×10^{-8} mol dm^{-3} S^{-1}.

(i)Calculate the number of moles per dm3 of hydrogen peroxide that had decomposed within the first 2 minutes (2mks)

- No. of seconds = 2 x 60 = 120 Sec

  Moles of H_2O_2 decomposed

  = $120 \times 6.0 \times 10^{-8} = 7.20 \times 10^{-6}$

(ii) In another experiment, the rate of decomposition was found to be 1.8×10^{-7} mol $dm^{-3}S^{-1}$. The difference in the two rates could have been caused by addition of a catalyst. State, giving reasons, one other factor that may have caused the difference in two rates of decomposition (2 marks)

- Concentration of H_2O_2 may be higher since concentration increases the rate of reaction.

MANYAM FRANCHISE
Discover!Learn!Apply

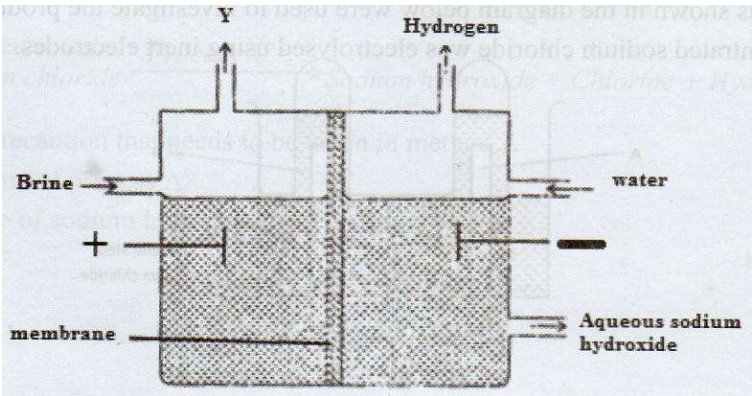

No.4.The set up below can be used to produce sodium electolysing brine.

(i) Identify gas Y. (1mk)

- *Chlorine or Cl*

(ii)Describe how aqueous sodium hydroxide is formed in setup above. (2mks)

- *Na^+ and H^+ migrate to the cathode. The H^+ ions are preferentially discharged liberating hydrogen gas. Cl^- and OH^- migrate to anode. The Cl^{-2} are preferentially discharged liberating Cl_2 gas. Na^+ migrate to anode through the membrane , they combine with OH to from NaOH*

(iii)One of the uses of sodium hydroxide is in manufacture of soaps. State one other use of sodium hydroxide. (1mk)

- *Glass making*
- *Separating components of air.*
- *Manufacture of soda lime, NaoCl and $NaClO_3$*
- *Purification of bauxite*
- *Used in science lab.*

(b) Study the information given in the table below and answer the questions that follow.

Half reactions	Electrode potential $E^{\theta}V$
$D^{2+}_{(aq)} + 2e \longrightarrow D_{(s)}$	-0.13
$E^{+}_{(aq)} + e \longrightarrow E_{(s)}$	+0.80
$F^{3+}_{(aq)} + e \longrightarrow F^{2+}_{(aq)}$	+0.68
$G^{2+}_{(aq)}\ 2e \longrightarrow G_{(s)}$	-2.87
$H^{2+}_{(aq)} + 2e \longrightarrow H_{(s)}$	+0.34
$J^{+}_{(aq)} + e \longrightarrow J_{(s)}$	-2.71

***(i)**

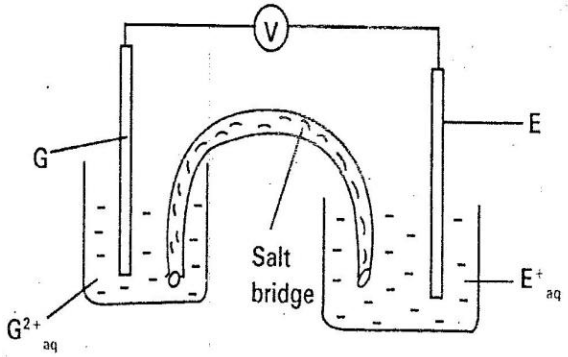

Construct an electrochemical cell that will produce the (3mks)*

(ii) Calculate the emf of the cell constructed in (i) above. (2mks)

- *E = Ered – Eox = + 0.80- (-2087) = + 3.67v*

(iii)Why is it not advisable to store a solution containing E^+ ions in the container made of H? (2mks)

- *H has a high tendancy to lose electrons hence will react with the solution by displacing E^+ ions*

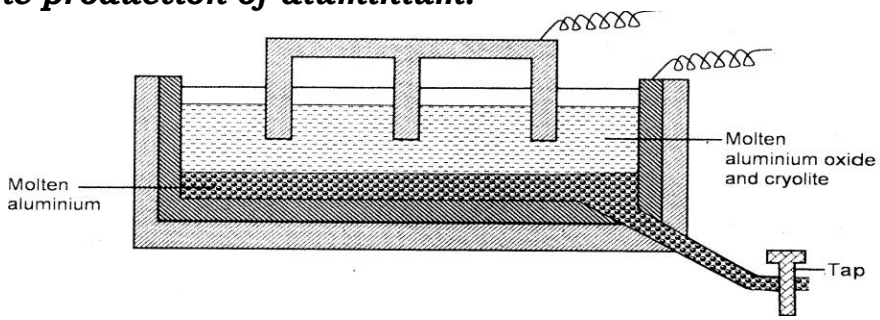

No.5.The diagram below represents a set up of an electrolytic cell that can be used in the production of aluminium.

(a)

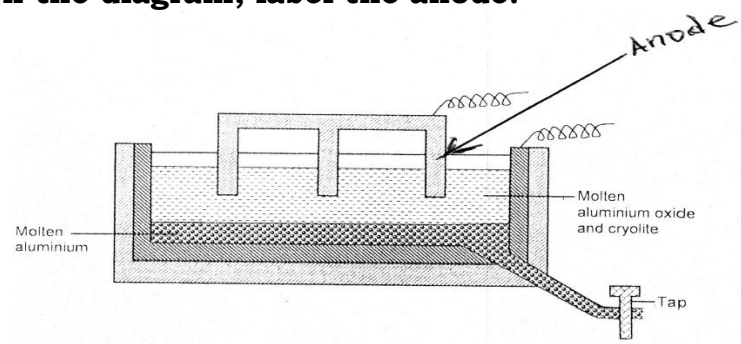

On the diagram, label the anode.

(b)Write the equation for the reaction at the anode.(1 mark)

- $2O^{2-}_{(1)} \rightarrow O_{2(g)} + 4e^-$

(c) Give a reason why the electrolytic process is not carried out below 950°C. (1 mark)

- *Aluminium oxide would solidify hence the ions will not be free to conduct current.*

(d)Give a reason why the production of aluminium is not carried out using reduction process (1 mark)

- *The common reducing agents such as carbon cannot reduce aluminium oxide.*

MANYAM FRANCHISE
Discover!Learn!Apply

(e)Give two reasons why only the aluminium ions are discharge

- *They are in higher concentration than Na^+ from cryolite*
- *Aluminium is lower than sodium in electrochemical series.*

(f)State two properties of duralumin that makes it suitable for use in aircraft industry.(2 marks)

- *It is stronger than pure aluminium*
- *It is light*

(g)Name two environmental effects caused by extraction of aluminium. (2 marks)

- *It causes land degradation due to mining the ores from deep down from the earth.*
- *Carbon (IV) Oxide produced cause global warming.*

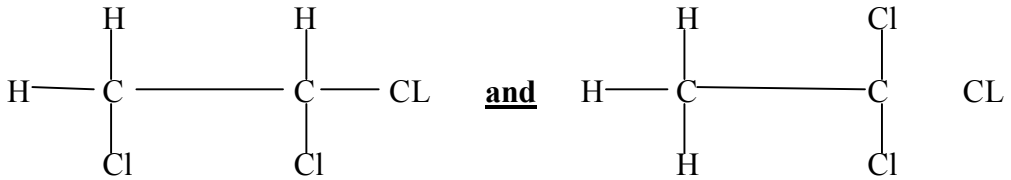

No.6.a)Draw the structural formula for all the isomers of C2H3CL3 (2marks)

b) Describe two chemical tests that can be used to distinguish between ethane and ethane. (4marks)

- *Add a few drops of acidified potassium dichromate with ethane the solution changes from orange to green while in ethane the solution remains orange*
- *Add a few drops of acidified potassium manganate with ethane solution changes from purple to clourless while in ethane the solution remains purple.*

c)

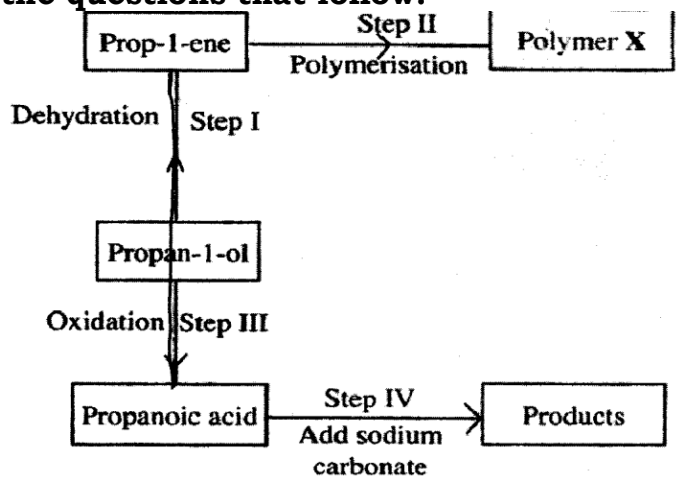

The following scheme represents various reactions starting with propan-i-ol.

Use it to answer the questions that follow.

i) Name one substance that can be used in step I. (1mark)

- *Concentrated sulphuric (VI) acid / Al_2O_3/ concentrated phosphoric (V)*

MANYAM FRANCHISE
Discover!Learn!Apply

***ii)**

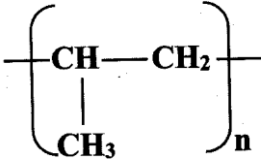

Give the general formula of X. (1 mark)*

iii)Write the equation for the reaction in step IV. (1mark)

- $Na_2CO_{3(aq)} + 2CH_3CH_2COOH_{(aq)} \rightarrow 2CH_3CH_2COONa_{(aq)} + H_2O_{(l)} + CO_{2(g)}$

iv) Calculate the mass of propan-I-ol which when burnt completely in air at room temperature and pressure would produce 18dm³ of gas. (C = 12.0; O = 16.0; H = 1.0; Molar gas volume = 24dm³) (3marks)

- $2C_3H_7OH_{(l)} + 9O_{2(g)} \rightarrow 6CO_{2(g)} + 8H_2O_{(l)}$

Moles of $CO_2 = \frac{18}{24}$

Moles of $CH_3CH_2CH_2OH = \frac{18}{24} \times \frac{1}{3}$

R.M.M of $CH_3CH_2CH_2OH = 60$

Mass of propan-I-OL $= \frac{18}{24} \times \frac{1}{3}$ x 60 = 15g

No. 7. (a) Write an equation to show the effect of heat on the nitrate of: (2 marks)

(i) Potassium

- $2\ KNO_{3\ (s)} \xrightarrow{heat} 2KNO_{2\ (s)} + O_{2(g)}$

(ii) Silver

- $2\ AgNO_{3(s)} \xrightarrow{heat} 2\ Ag_{(s)} + 2NO_{2\ (g)} + O_{2\ (g)}$

(b) The table below gives information about elements Ai, A2, A3, and A4

Element	Atomic Number	Atomic Radius (nm)	Ionic radius (nm)
A_1	3	0.134	0.074
A_2	5	0.090	0.012
A_3	13	0.143	0.050
A_4	17	0.099	0.181

i) In which period of the periodic table is element A2? Give a reason. (2 marks)

- *Period 2, two energy levels*

(ii) Explain why the atomic radius of:

I. Ai is greater than that of A2;

- *A_2 has greater atomic number than A_1*
- *A_2 has greater nucleus charge than A_1*
- *A_2 has more protons than A_1*
- *Therefore across the period from left to right nuclear charge, exert greater pull on electrons hence reduction in size.*

II. A4 is smaller than its ionic radius. (2 marks)

- *A_4 gains electrons, incoming electron is repelled by existing electrons then electrons cloud increases.*

(iii) Select the element which is in the same group as A3.(1 n

- A_2

***(iv)**

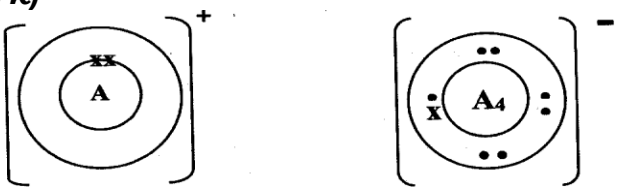

Using dots (•) and crosses(x) to represent outermost electrons, draw a diagramto show the bonding in the compound formed when Ai reacts with A4. (1 mark)*