NAME.....ADM NO..... .....C/NO .....CLS.....

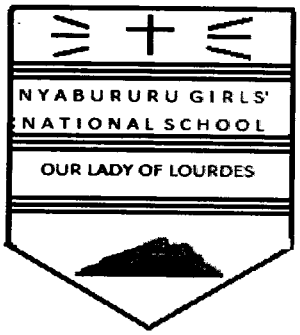

DATE DONE	
INVIGILATOR	
DATE RETURNED	
DATE REVISED	

COMPUTER STUDIES
FORM 1 C.A.T 1
TERM3 2016
TIME: 2 HOURS

INSTRUCTIONS TO CANDIDATES

- Write your NAME and ADM NUMBER in the spaces provides above
- write the date of examination in the spaces provided
- Answer **ALL** questions in the spaces provided

Www.Nanyamfranchise.Com

1. List three advantages of a plotter over normal printer machines 3mrks

.....

.....

.....

.....

.....

2. Give two advantages of using sound output devices 2mrks

.....

.....

.....

3. George connected new multimedia speakers to his computer and tried to play his favorite music CD, but no sound came out. Suggest four problems that might have occurred 4mks

.....

.....

.....

.....

.....

4. List down 4 factors to consider when buying an output device 4mrks

.....

.....

.....

.....

.....

5. Define the following terms

a. Port 3mrks

.....

.....

b. Data interface cable

.....

.....

c. Power cable

.....

.....

6. State the function of the power supply unit found in the system unit 2mks

.....

.....

.....

7. a. Name any two peripheral devices which get their power supply through ports 2mrks

.....

.....

b. State the type of port that would commonly be used to connect the following devices 3mrks

(i) Mouse .....

(ii) Modem .....

(iii) External CD drive .....

8. a. Explain two differences between serial and parallel communication ports of a computer 2mrks

.....

.....

.....

b. Give two major advantages of a USB interface cable over other cables in the computer 2mrks

.....

.....

.....

Www.Mariyamfranchise.Com

9. Outline three precautions one should take when assembling a computer 3mrks

.....

.....

.....

.....

10. State four factors which you would consider when selecting computer hardware for an organization 4mks

.....

.....

.....

.....

.....

11. a. List four types of keys found on a computer keyboard, giving an example of each 4mrks

.....

.....

.....

.....

.....

.....

b. Name the keyboard keys that will help you: 2mks

(i) Type the upper character in a key

.....

(ii) Execute a selected command

.....

12.

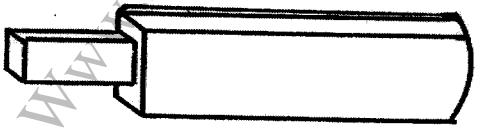

The diagram below shows as example of a secondary

a. Identify the name of the devices 1mrk

.....

.....

13. List down two advantages of this device above (a) 2mrks

.....

.....

.....

www.Manyamfranchise.Com

14. The following are common storage media used with computer systems

i. 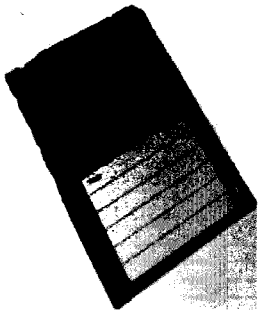 ii. 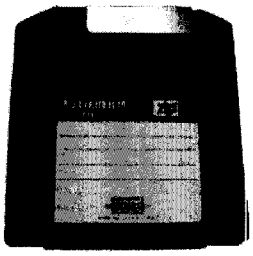 iii. 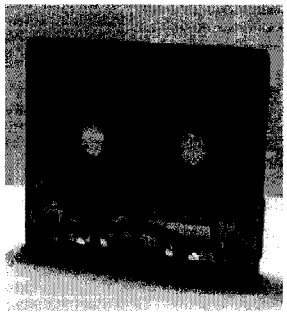 iv. 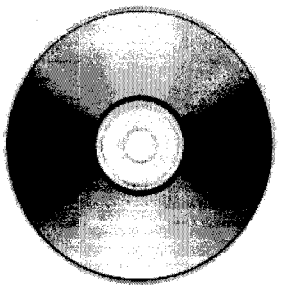

a. Identify the four types of storage media 4mrks

i. .....

ii. .....

iii. .....

iv. .....

15. Draw and label the internal structure of a floppy disk 3mrks

Www.Manyamfranchise.Com

16. Compare storage device (i) and (iii) above 2mrks

.....

.....

.....

.....

17. Give two differences between a Digital Versatile Disk and a Video Compact Disk 2mrks

Digital Versatile Disk	Compact Disk

18. Differentiate between a CD-R and a CD-RW 2mrks

.....

.....

.....

.....

19. Differentiate between direct access storage and sequential access storage 2mrks

.....

.....

.....

.....

20. List two factors to consider before choosing a storage device for backup 2mrks

.....

.....

.....

21. The table below shows a summary of standard symbols used to denote an interface, name the give the names of the ports given by the symbols 5mrks

Www.Manyanfranchise.Com

Symbol	Port

22. State any two advantages of a USB interface cable 2mrks

.....

.....

.....

23. Differences between serial and parallel communication ports 2mrks

.....

.....

.....

24. List any two functions of the power supply unit 2mrks

.....

.....

.....

25.

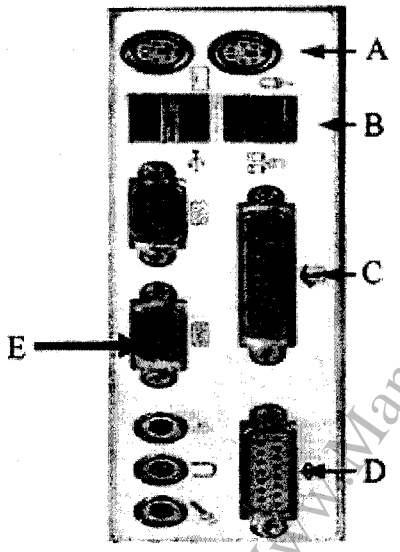

Identify the following types of ports. (5 marks)

www.Manyamfranchise.Com

A.....

B.....

C.....

D.....

F.....

26. Define the term computer software 1mrk

.....

.....

27. Distinguish between system software and application software. 2mrks

.....

.....

.....

.....

28. List any two sub-categories of a system software 2mrks

.....

.....

.....

29. Which software would you use for the following? 3mrks

(a) Production of a reports for a company:

.....

(b) Management of records in a firm

.....

(c) Manipulation of numeric data collected from a research station

.....

30. List any two factors to consider when selecting software 2mrks

.....

.....

.....

31. Give five differences between a CRT and a flat panel screen 5mrks

CRT (cathode ray tube)	**Flat panel screen**

Www.Manyamfonoise.Com

32. Calculate the capacity in MB of a two sided floppy disk with 6 sectors per surface, and 512 bytes per sector. 3mrks

33. A double – sided disk contains 40 tracks on each side. The tracks are divided into 9 sectors of 512 bytes each. What is the total capacity of the disk in megabytes? 4mrks

34. How many 1.44mb diskettes would be used to store data that require storage space of 4.7GB? 4mrks

Www.Manyanfranchise.Com